Name: _____

New York State Testing Program

2016 Common Core Mathematics Test Book 1

Grade 6

April 13–15, 2016

Released Questions

Developed and published under contract with the New York State Education Department by Questar Assessment, Inc., 5550 Upper 147th Street West, Apple Valley, MN 55124. Copyright © 2016 by the New York State Education Department.

Book 1

TIPS FOR TAKING THE TEST

Here are some suggestions to help you do your best:

- Read each question carefully and think about the answer before choosing your response.
- You have been provided with mathematics tools (a ruler and a protractor) and a reference sheet to use during the test. It is up to you to decide when each tool and the reference sheet will be helpful. You should use mathematics tools and the reference sheet whenever you think they will help you to answer the question.
- Plan your time.

11 Jason has a coupon for \$2.50 off any electronic book from an online book store. If the original price, in dollars, of an electronic book is p and the discounted price, in dollars, is d, which table shows the relationship between p and d?

A

p	3.00	4.00	5.00	6.00
d	0.50	1.50	2.50	3.50

B

p	3.00	4.00	5.00	6.00
d	5.50	6.50	7.50	8.50

C

p	3.00	4.00	5.00	6.00
d	2.50	2.50	2.50	2.50

D

p	3.00	4.00	5.00	6.00
d	7.50	10.00	12.50	15.00

12 Which pair of expressions below are equivalent?

A $7(2x)$ and $9x$

B $3x + 5x$ and $15x$

C $4(2x - 6)$ and $8x - 24$

D $x + x + x + x$ and x^4

13 An art teacher had $\frac{2}{3}$ gallon of paint to pour into containers. If he poured $\frac{1}{8}$ gallon of paint into each container until he ran out of paint, how many containers had paint in them, including the one that was partially filled?

A 1

B 3

C 5

D 6

GO ON

14 The coordinates of point F are (1, 0.5) and the coordinates of point G are (– 1, – 0.5). Which coordinate plane below correctly shows the locations of points F and G?

A

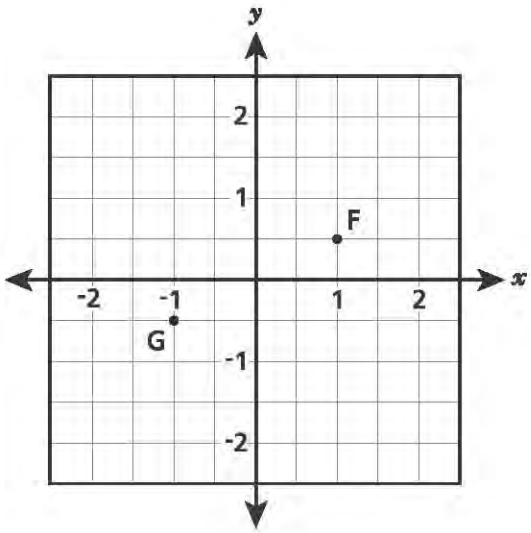

C

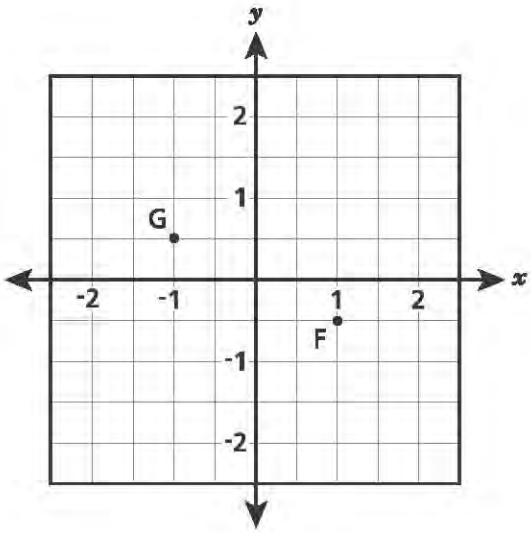

B

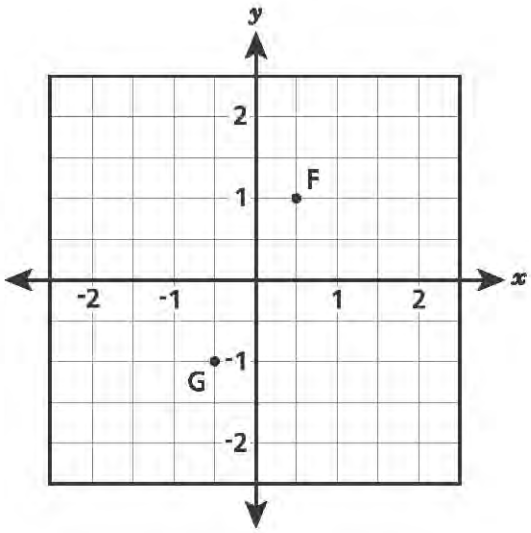

D

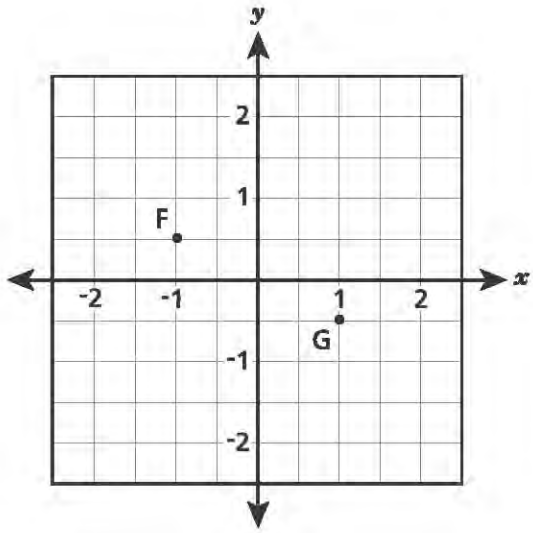

GO ON

15 Last year, Chesa made 32 one-cup servings of soup for a school party. This year, she will make two times the amount of soup that she made last year. How many gallons of soup will Chesa make this year?

A 64

B 16

C 4

D 2

16 A shelf has four books on it. The weight, in pounds, of each of the four books on the shelf is listed below.

2.5, 3.2, 2.7, 2.3

Which inequality represents the weight, *w*, of any book chosen from the shelf?

A $w > 2.3$

B $w < 2.4$

C $w > 3.2$

D $w < 3.3$

GO ON

17

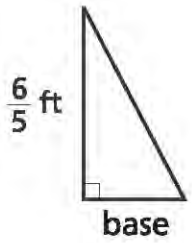

The area of the triangle below is $\frac{2}{5}$ square foot.

What is the length, in feet, of the base of the triangle?

A $\frac{24}{25}$

B $\frac{25}{24}$

C $\frac{2}{3}$

D $\frac{3}{2}$

18 Point M represents the opposite of $-\frac{1}{2}$ and point N represents the opposite of $\frac{5}{2}$. Which number line correctly shows points M and N?

A
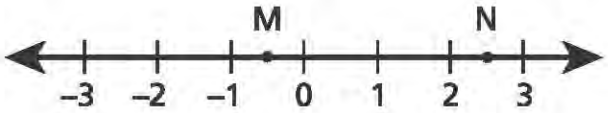

B
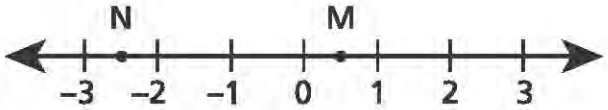

C
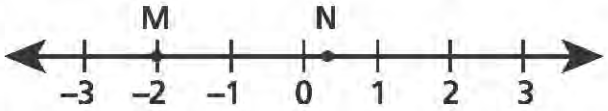

D
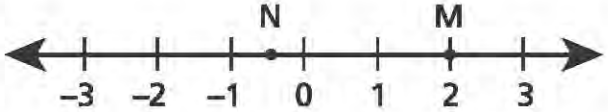

19 The weight of an object on the moon, m, is about $\frac{1}{6}$ of the object's weight on Earth, e. Which equation represents the approximate weight of an object on the moon in terms of the object's weight on Earth?

A $m = \frac{1}{6} + e$

B $m = \frac{e}{6}$

C $m = 6 + e$

D $m = 6e$

GO ON

20 The table below shows different possibilities for the number of games a team would need to win to maintain a certain percentage of wins.

POSSIBLE BASEBALL GAMES WON

Number of Games Won	Number of Games Played
6	10
24	40
36	60
42	70

Which ratio of the number of games won to the number of games played could also be included in this table?

A 18 : 20

B 30 : 20

C 18 : 30

D 50 : 30

21 The table below lists the coordinates of four points.

COORDINATES

x	y
1	5
2	7
3	9
4	11

If x represents any number in the first column, which expression can always be used to find the value of y in the second column?

A $5x$

B $x + 2$

C $x + 4$

D $2x + 3$

22 Which expression is represented by the phrase "the square of y decreased by the quotient of 28 and 7"?

A $\frac{28}{7} - y^2$

B $y^2 - \frac{28}{7}$

C $\frac{28}{7 - y^2}$

D $\frac{28}{y^2 - 7}$

GO ON

Grade 6
2016 Common Core Mathematics Test Book 1
April 13–15, 2016

Name: _____

New York State Testing Program

2016 Common Core Mathematics Test Book 2

Grade 6

April 13–15, 2016

Released Questions

Developed and published under contract with the New York State Education Department by Questar Assessment, Inc., 5550 Upper 147th Street West, Apple Valley, MN 55124. Copyright © 2016 by the New York State Education Department.

Book 2

TIPS FOR TAKING THE TEST

Here are some suggestions to help you do your best:

- Read each question carefully and think about the answer before choosing your response.
- You have been provided with mathematics tools (a ruler, protractor, and calculator) and a reference sheet to use during the test. It is up to you to decide when each tool and the reference sheet will be helpful. You should use mathematics tools and the reference sheet whenever you think they will help you to answer the question.
- Plan your time.

27 A recipe for lemonade calls for 1 cup of sugar and 5 cups of water. How much sugar is used per cup of water?

A $\frac{1}{6}$ cup

B $\frac{1}{5}$ cup

C $\frac{1}{4}$ cup

D $\frac{5}{1}$ cup

28 Sam paid $8.28 for 18 stamps. At this rate, how much would it cost Sam to buy 12 stamps?

A $2.19

B $2.28

C $3.72

D $5.52

29 John's friend told him that he could earn $49 for handing out flyers at a local concert. John wants to calculate the hourly rate. If he works a total of 3.5 hours, the equation $\mathbf{3.5}x = \mathbf{49}$ can be used to determine his hourly rate. What would John's hourly rate be, in dollars?

A $1.40

B $14.00

C $45.50

D $171.50

GO ON

30

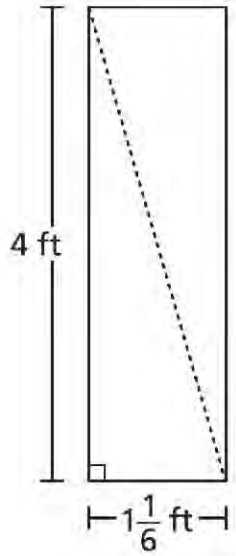

Theo made sails for a model boat. He cut along the diagonal of a rectangular piece of cloth to make two sails, as shown below.

What was the area, in square feet, of one sail?

A $9\frac{1}{3}$

B $4\frac{2}{3}$

C $2\frac{7}{12}$

D $2\frac{1}{3}$

34 The area of an airplane's wings is related to the airplane's lifting force, which holds the airplane in the air. The table below lists several wing areas and the corresponding lifting forces.

AIRPLANE LIFTING FORCE

Area of Wings (square feet)	Lifting Force (pounds)
125	1,875
150	2,250
175	2,625
250	3,750
x	5,625
420	y

The ratio of lifting force to area is equivalent for all pairs in the table. What are the values of x and y?

A x = 375 square feet and y = 7,500 pounds

B x = 335 square feet and y = 7,500 pounds

C x = 375 square feet and y = 6,300 pounds

D x = 335 square feet and y = 6,300 pounds

GO ON

36 Simon used 3 pears and 9 apples to make a fruit salad. What was the ratio of the number of pears to the number of apples in the fruit salad?

A **1 : 3**

B **1 : 4**

C **1 : 6**

D **1 : 9**

37

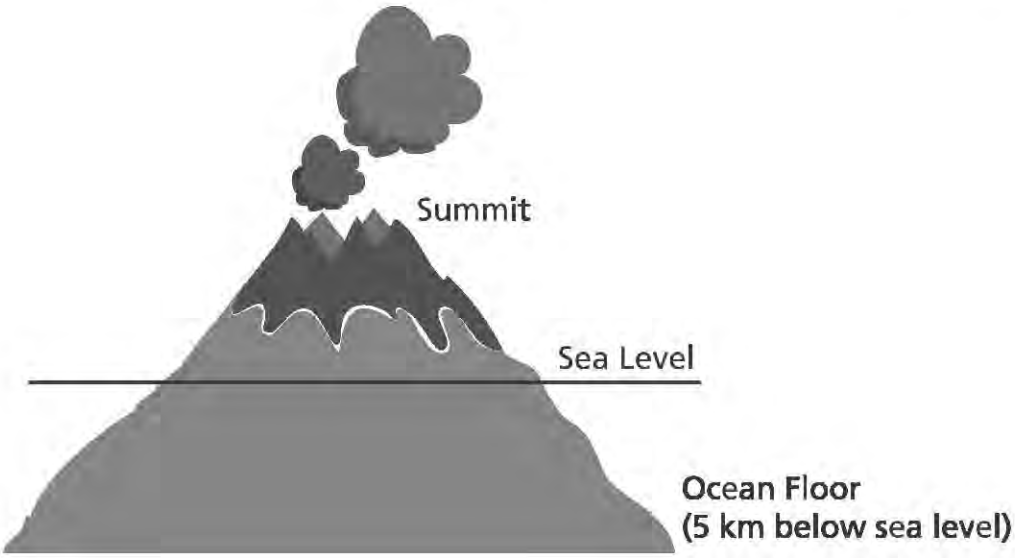

The summit of a volcano is 10 kilometers (km) above the ocean floor, as shown below.

If the ocean floor has an elevation of **−5** kilometers, which statement describes the elevation of sea level and the summit?

A The elevation of sea level is 0 km and the elevation of the summit is 5 km.

B The elevation of sea level is 5 km and the elevation of the summit is 5 km.

C The elevation of sea level is 0 km and the elevation of the summit is 10 km.

D The elevation of sea level is 5 km and the elevation of the summit is 10 km.

38 The Frenchtown Roller Rink charges a $5 entrance fee and an hourly rate for roller skating. The total cost for roller skating depends on the number of hours a person skates. The table below represents the total cost of skating for different numbers of hours.

ROLLER SKATING COST

Number of Hours (h)	Total Cost in Dollars (c)
0	5
1	8
2	11
3	14
4	17

Which equation represents the relationship between the cost, c, and the number of hours, h?

A $c = 8h$

B $c = 5h + 3$

C $c = 2h + 7$

D $c = 3h + 5$

39 Fei Yen's dog eats 8 ounces of dog food each day. Fei Yen bought a 28-pound bag of dog food. How many 8-ounce servings are in a 28-pound bag of dog food?

A 14

B 56

C 224

D 448

GO ON

40 Point A and point B are placed on a number line. Point A is located at -20 and point B is 5 less than point A. Which statement about point B is true?

A It is located at -25 and is to the right of point A on the number line.

B It is located at -15 and is to the right of point A on the number line.

C It is located at -25 and is to the left of point A on the number line.

D It is located at -15 and is to the left of point A on the number line.

41 Chakan worked at the warehouse after school. He earned \$9.25 per hour stacking boxes. Which equation correctly relates Chakan's total earnings, d, to the number of hours he worked, h?

A $d = 9.25h$

B $h = 9.25d$

C $d = \frac{9.25}{h}$

D $h = \frac{9.25}{d}$

42

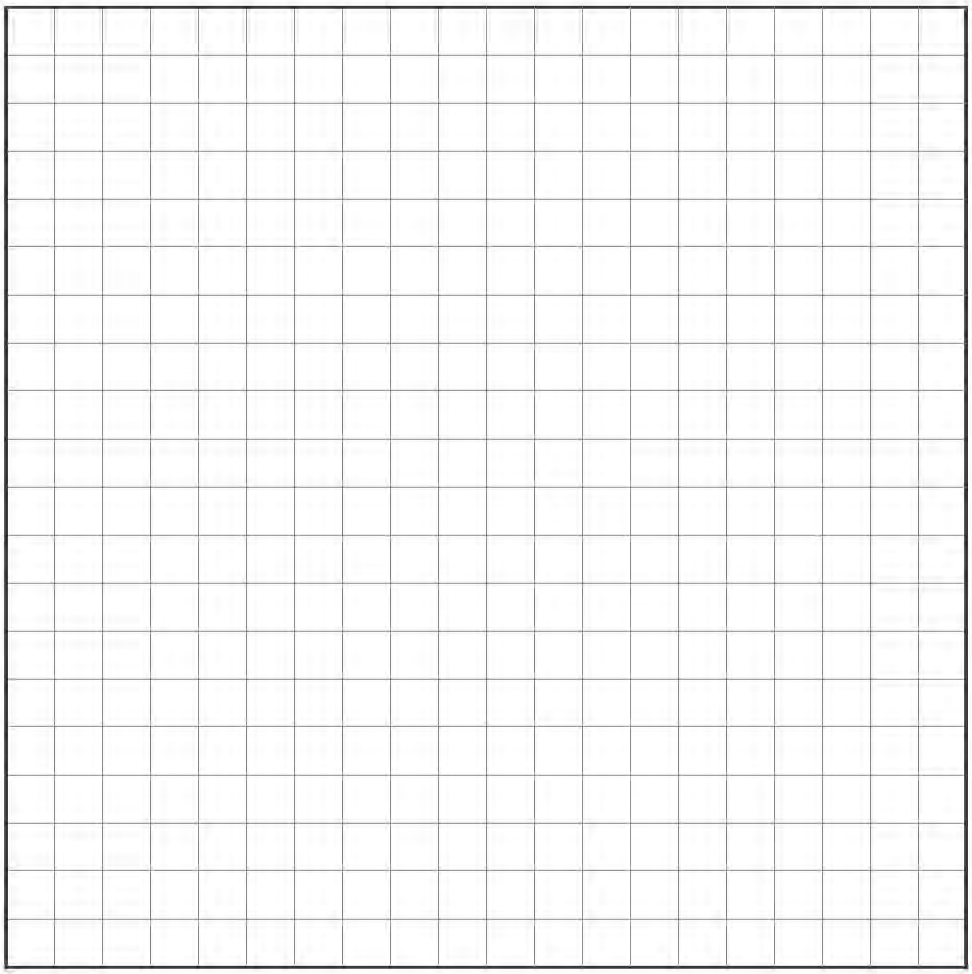

Bronson is using a coordinate plane to design a rectangular swimming pool. He will plot points on the coordinate plane to mark the vertices of the rectangular pool bottom. If Bronson plots the first three points at (5, 3), (5, 13), and (30, 13), what would be the coordinates of the fourth point?

A **(30, 5)**

B **(20, 13)**

C **(5, 28)**

D **(30, 3)**

You may use the grid below to help you solve the problem.

GO ON

43 Residents of a small city voted on whether to allow a developer to build a shopping center. The number of votes in favor of the shopping center was 4,400. The number of votes against the shopping center was 17,600. What percent of the voters were **in favor** of building the shopping center?

A 20%

B 25%

C 40%

D 44%

44 Maddy had a piece of ribbon that was $3\frac{1}{2}$ yards long. She used this ribbon to make bows. Each bow was made from a piece of the ribbon that was $\frac{3}{4}$ yard long. This situation can be represented by the equation $3\frac{1}{2} \div \frac{3}{4} = 4\frac{2}{3}$. Which statement **best** describes what the quotient $4\frac{2}{3}$ represents in the situation above?

A Maddy had bows that were each $4\frac{2}{3}$ yards long.

B Maddy had $4\frac{2}{3}$ yards of ribbon left after making the bows.

C Maddy made 4 bows from the piece of ribbon and had $\frac{2}{3}$ of a yard left.

D Maddy made 4 bows from the piece of ribbon and had enough left for $\frac{2}{3}$ of a bow.

45

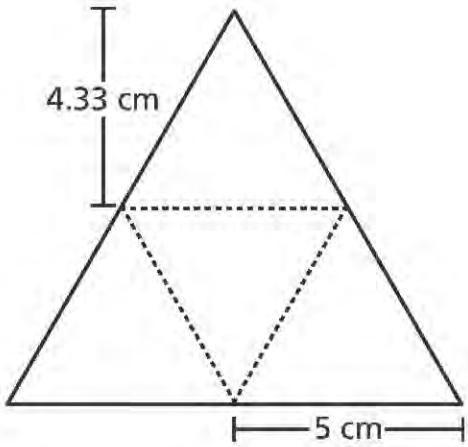

The figure below shows the net of a triangular pyramid. The given height is rounded to the nearest hundredth.

If all the triangles are equilateral, what is the surface area of the pyramid in square centimeters?

A 86.6

B 43.3

C 32.48

D 10.83

46 Zelma buys p pounds of bananas for 40 cents per pound. She pays the clerk with a twenty-dollar bill. The clerk subtracts the total cost of the bananas from the twenty-dollar bill to determine the amount of change to give Zelma.

Which expression represents the amount of change Zelma should receive?

A $p - 20$

B $20 - 40p$

C $20 - 0.40p$

D $0.40p - 20$

GO ON

47 The table below lists four masses and their corresponding approximate weights on Earth.

MASSES AND CORRESPONDING WEIGHTS

Mass (kilograms)	Weight (Newtons)
20	196
50	490
x	1078
130	1274
140	1372

The ratio of weight to mass is constant. Which statement describes the ratio of weight to mass and the value of x in the table?

A The ratio is $\frac{98}{10}$; $x = 90$

B The ratio is $\frac{98}{10}$; $x = 110$

C The ratio is $\frac{10}{98}$; $x = 90$

D The ratio is $\frac{10}{98}$; $x = 110$

48 What value of y makes the equation below true?

$$y + 2.9 = 11$$

A 8.1

B 8.9

C 9.1

D 13.9

49 A scientist studied the migration patterns of two types of whales.

- The humpback whales traveled 2,240 miles in 28 days.
- The gray whales traveled 2,368 miles in 32 days.

If the humpback whales had traveled at the same rate for 32 days, how many more miles would they have traveled than the gray whales?

A 128

B 192

C 280

D 408

GO ON

Grade 6
2016 Common Core Mathematics Test Book 2
April 13–15, 2016

Name: _____

New York State Testing Program

2016 Common Core Mathematics Test Book 3

Grade 6

April 13–15, 2016

Released Questions

Developed and published under contract with the New York State Education Department by Questar Assessment, Inc., 5550 Upper 147th Street West, Apple Valley, MN 55124. Copyright © 2016 by the New York State Education Department.

Book 3

TIPS FOR TAKING THE TEST

Here are some suggestions to help you do your best:

- Read each question carefully and think about the answer before writing your response.
- You have been provided with mathematics tools (a ruler, a protractor, and a calculator) and a reference sheet to use during the test. It is up to you to decide when each tool and the reference sheet will be helpful. You should use mathematics tools and the reference sheet whenever you think they will help you to answer the question.
- Be sure to show your work when asked.
- Plan your time.

52

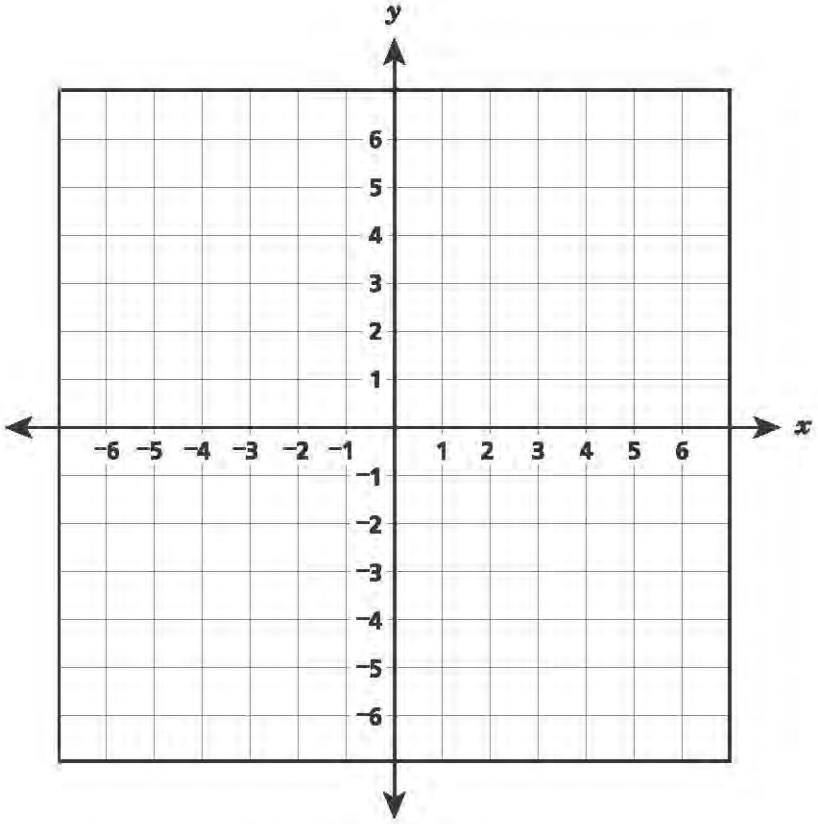

The coordinate grid below represents a town. Curtis's house is at **(– 4, – 6)** and Jean's house is at **(– 4, 3)**. Plot the points where Curtis's house and Jean's house are located.

Each unit on the grid represents 1 mile. If Curtis can ride his bike at a constant rate of 12 miles per hour, how many minutes would it take Curtis to ride from his house to Jean's house?

Answer _____ minutes

GO ON

53 On Saturday, a minor league baseball team gave away baseball cards to each person entering the stadium. One group received 28 baseball cards. A second group received 68 baseball cards. If **each person** entering the stadium received the same number of cards, what was the **greatest** possible number of baseball cards that each person could have received?

Show your work.

Answer _____ baseball cards

GO ON

54 Expressions *A*, *B*, and *C* are shown below.

A	*B*	*C*
$20^2 - 18^2$	$8\left(4^2\right) + 2^4$	$15^2 - 3^4$

Which expression or expressions have the same value as 12^2?

Show your work.

Answer _____

GO ON

55

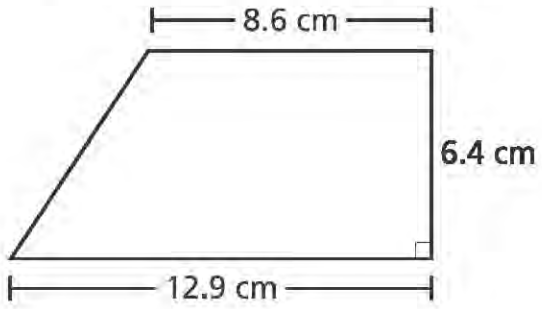

What is the area, in square centimeters, of the trapezoid below?

Show your work.

Answer _____ square centimeters

GO ON

56

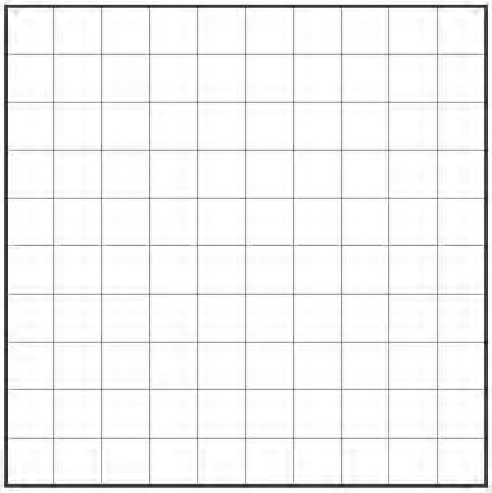

A park planner is designing a dog park. He wants to use a metal fence to enclose a kennel at the dog park. The vertices of the fence are shown below. The units on the coordinate plane are yards.

- Point A **(4, − 4)**
- Point B **(− 4, − 4)**
- Point C **(− 4, 3)**
- Point D **(1, 3)**
- Point E **(1, − 1)**
- Point F **(4, − 1)**

The park planner wants to add a gate between points A and F. He will not put metal fencing on that side. What is the total number of yards of metal fencing that will be needed for the kennel at the dog park?

Show your work.

You may use the grid below to help you solve the problem.

Answer _____ yards

GO ON

57

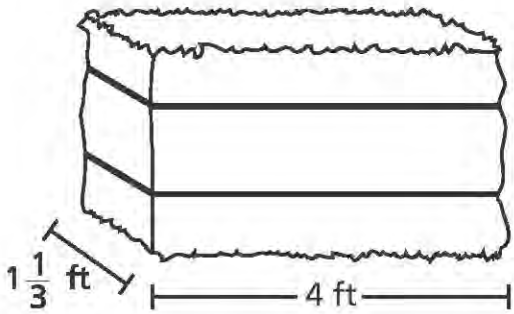

A farmer stacked hay bales. The length and width of each hay bale are shown below.

The volume of each hay bale is $10\frac{2}{3}$ cubic feet. The farmer stacked eight hay bales on top of one another. What is the height, in feet, of the stacked hay bales?

Show your work.

Answer _____ feet

GO ON

58

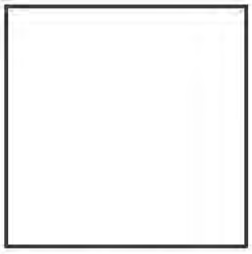

A square with one side length represented by an expression is shown below.

$$6(3x + 8) + 32 + 12x$$

Use the properties of operations to write three different equivalent expressions to represent the lengths of the other three sides of the square. One of your expressions should contain only two terms.

Show your work.

Answer

_____

_____

GO ON

59 A carpenter built three bookcases, A, B, and C, to stand next to each other along a wall. The total length of the wall is 456 centimeters. The carpenter will build two more bookcases, D and E, along the same wall. These two bookcases will have equal widths. The widths of bookcases A, B, and C are shown in the table below.

WIDTHS OF BOOKCASES

Bookcase	Width (centimeters)
A	132
B	94
C	108
D	w
E	w

Write and solve an equation to determine w, the greatest possible width for bookcases D and E.

Show your work.

Answer w = _____ centimeters

GO ON

60 Darnell's car used 8 gallons of gasoline to travel 340 miles. After a mechanic worked on the car, it used 7 gallons of gasoline to travel 350 miles. If the price of gasoline was approximately $4.00 per gallon, how much less, to the nearest cent per mile, did it cost to run the car after the mechanic worked on it?

Show your work.

Answer _____ cent(s) per mile

GO ON

61 The circus had one performance at the Dewey Civic Center and one at the Atlantic Auditorium. The Dewey Civic Center has 1,600 seats. Tickets for 85% of the total number of seats were sold. How many tickets were sold?

Show your work.

Answer _____ tickets

Atlantic Auditorium has 850 seats. Tickets were sold for 816 of the seats. For what percent of the seats were tickets sold?

Show your work.

Answer _____ %

STOP

Place Student Label Here

Grade 6
2016 Common Core Mathematics Test Book 3
April 13–15, 2016

THE STATE EDUCATION DEPARTMENT

THE UNIVERSITY OF THE STATE OF NEW YORK / ALBANY, NY 12234

2016 Mathematics Tests Map to the Standards

Grade 6 **Released Questions Available on EngageNY**

Question	Type	Key	Points	Standard	Cluster	Secondary Standard(s)	Multiple Choice Questions: Percentage of Students Who Answered Correctly (P-Value)	Constructed Response Questions: Average Points Earned	Constructed Response Questions: P-Value (Average Points Earned ÷ Total Possible Points)
Book 1									
11	Multiple Choice	A	1	CCSS.Math.Content.6.EE.C.9	Expressions and Equations		0.62		
12	Multiple Choice	C	1	CCSS.Math.Content.6.EE.A.4	Expressions and Equations		0.54		
13	Multiple Choice	D	1	CCSS.Math.Content.6.NS.A.1	The Number System		0.47		
14	Multiple Choice	A	1	CCSS.Math.Content.6.NS.C.6c	The Number System		0.77		
15	Multiple Choice	C	1	CCSS.Math.Content.6.RP.A.3d	Ratios and Proportional Relationships		0.35		
16	Multiple Choice	D	1	CCSS.Math.Content.6.EE.B.8	Expressions and Equations		0.38		
17	Multiple Choice	C	1	CCSS.Math.Content.6.NS.A.1	The Number System	CCSS.Math.Content.6.G.A.1	0.48		
18	Multiple Choice	B	1	CCSS.Math.Content.6.NS.C.6a	The Number System	CCSS.Math.Content.6.NS.C.6c	0.64		
19	Multiple Choice	B	1	CCSS.Math.Content.6.EE.C.9	Expressions and Equations		0.47		
20	Multiple Choice	C	1	CCSS.Math.Content.6.RP.A.3a	Ratios and Proportional Relationships		0.62		
21	Multiple Choice	D	1	CCSS.Math.Content.6.EE.B.6	Expressions and Equations		0.54		
22	Multiple Choice	B	1	CCSS.Math.Content.6.EE.A.2a	Expressions and Equations		0.59		
Book 2									
27	Multiple Choice	B	1	CCSS.Math.Content.6.RP.A.2	Ratios and Proportional Relationships		0.82		
28	Multiple Choice	D	1	CCSS.Math.Content.6.RP.A.3b	Ratios and Proportional Relationships		0.71		
29	Multiple Choice	B	1	CCSS.Math.Content.6.EE.B.7	Expressions and Equations	CCSS.Math.Content.6.RP.A.3b	0.72		
30	Multiple Choice	D	1	CCSS.Math.Content.6.G.A.1	Geometry		0.38		
34	Multiple Choice	C	1	CCSS.Math.Content.6.RP.A.3a	Ratios and Proportional Relationships		0.62		
36	Multiple Choice	A	1	CCSS.Math.Content.6.RP.A.1	Ratios and Proportional Relationships	CCSS.Math.Content.6.RP.A.3	0.78		
37	Multiple Choice	A	1	CCSS.Math.Content.6.NS.C.5	The Number System		0.29		

Grade 6 **Released Questions Available on EngageNY**

Question	Type	Key	Points	Standard	Cluster	Secondary Standard(s)	Multiple Choice Questions: Percentage of Students Who Answered Correctly (P-Value)	Constructed Response Questions: Average Points Earned	Constructed Response Questions: P-Value (Average Points Earned ÷ Total Possible Points)
38	Multiple Choice	D	1	CCSS.Math.Content.6.EE.C.9	Expressions and Equations		0.46		
39	Multiple Choice	B	1	CCSS.Math.Content.6.RP.A.3d	Ratios and Proportional Relationships		0.41		
40	Multiple Choice	C	1	CCSS.Math.Content.6.NS.C.7a	The Number System		0.46		
41	Multiple Choice	A	1	CCSS.Math.Content.6.EE.C.9	Expressions and Equations		0.59		
42	Multiple Choice	D	1	CCSS.Math.Content.6.G.A.3	Geometry	CCSS.Math.Content.6.NS.C.6c	0.68		
43	Multiple Choice	A	1	CCSS.Math.Content.6.RP.A.3c	Ratios and Proportional Relationships		0.34		
44	Multiple Choice	D	1	CCSS.Math.Content.6.NS.A.1	The Number System		0.26		
45	Multiple Choice	B	1	CCSS.Math.Content.6.G.A.4	Geometry		0.40		
46	Multiple Choice	C	1	CCSS.Math.Content.6.EE.A.2a	Expressions and Equations		0.48		
47	Multiple Choice	B	1	CCSS.Math.Content.6.RP.A.3a	Ratios and Proportional Relationships	CCSS.Math.Content.6.RP.A.1	0.42		
48	Multiple Choice	A	1	CCSS.Math.Content.6.EE.B.5	Expressions and Equations	CCSS.Math.Content.6.NS.B.3	0.85		
49	Multiple Choice	B	1	CCSS.Math.Content.6.RP.A.3b	Ratios and Proportional Relationships	CCSS.Math.Content.6.RP.A.2	0.54		
Book 3									
52	Constructed Response		2	CCSS.Math.Content.6.NS.C.8	The Number System	CCSS.Math.Content.6.RP.A.3		1.10	0.55
53	Constructed Response		2	CCSS.Math.Content.6.NS.B.4	The Number System			0.82	0.41
54	Constructed Response		2	CCSS.Math.Content.6.EE.A.1	Expressions and Equations			1.11	0.55
55	Constructed Response		2	CCSS.Math.Content.6.G.A.1	Geometry	CCSS.Math.Content.6.NS.B.3		0.70	0.35
56	Constructed Response		2	CCSS.Math.Content.6.NS.C.8	The Number System	CCSS.Math.Content.6.G.A.3		0.79	0.39
57	Constructed Response		2	CCSS.Math.Content.6.G.A.2	Geometry	CCSS.Math.Content.6.EE.A.2c		0.56	0.28
58	Constructed Response		3	CCSS.Math.Content.6.EE.A.3	Expressions and Equations			0.59	0.20
59	Constructed Response		3	CCSS.Math.Content.6.EE.B.7	Expressions and Equations			1.01	0.34
60	Constructed Response		3	CCSS.Math.Content.6.RP.A.2	Ratios and Proportional Relationships			0.37	0.12
61	Constructed Response		3	CCSS.Math.Content.6.RP.A.3c	Ratios and Proportional Relationships			1.24	0.41

*This item map is intended to identify the primary analytic skills necessary to successfully answer each question. However, some questions measure proficiencies described in multiple standards, including a balanced combination of procedural and conceptual understanding.